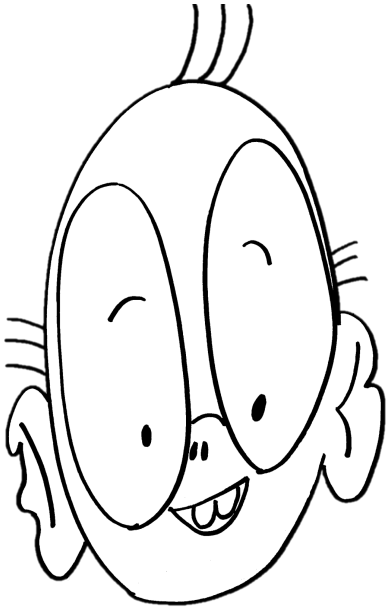

Zombie Math

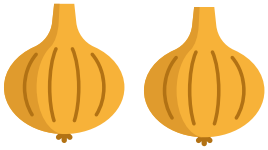

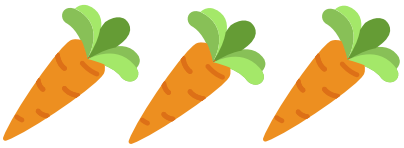

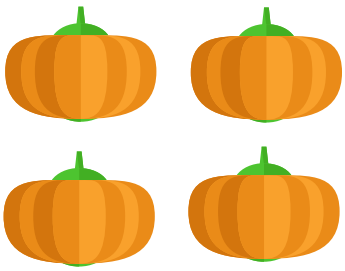

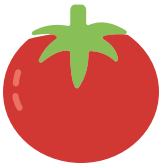

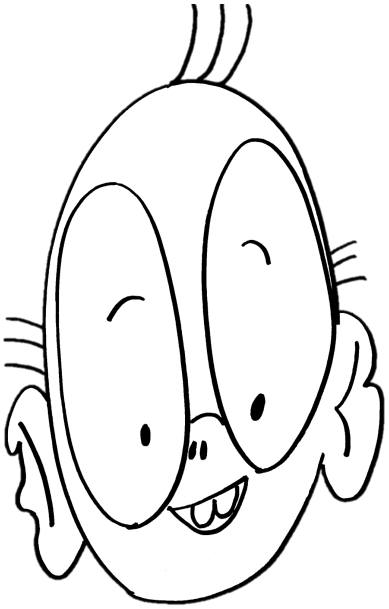

Draw more vegetables to make 10

Zombie Math

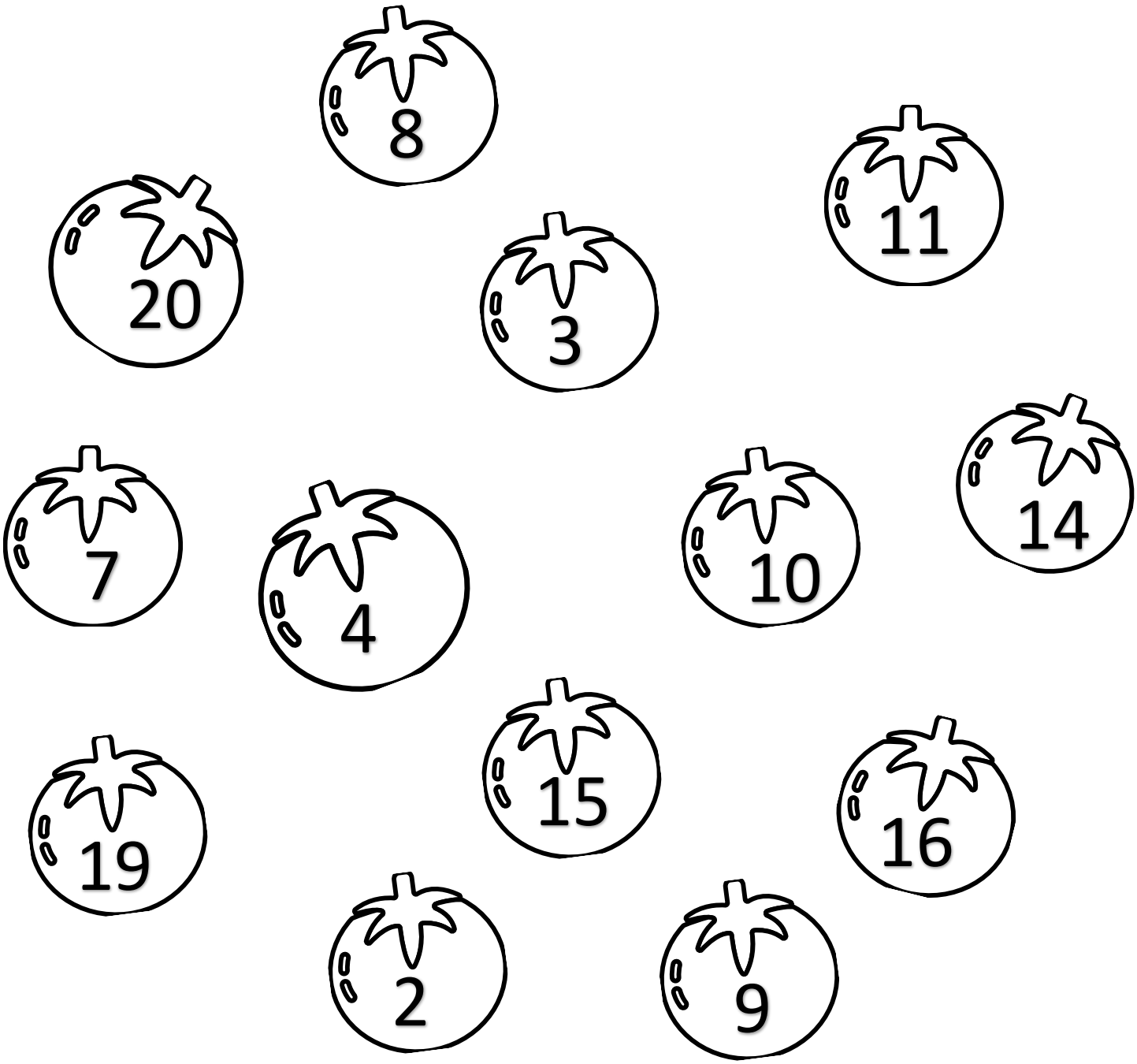

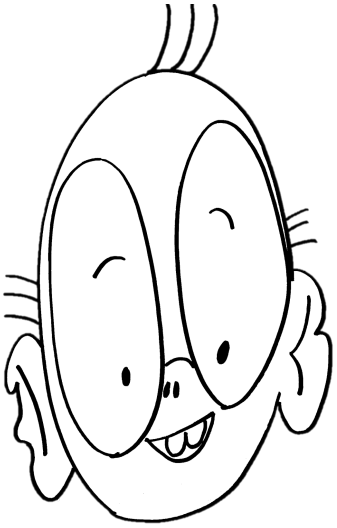

Color the even numbered tomatoes red
and the odd numbered tomatoes yellow.

Zombie Math

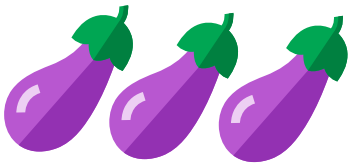

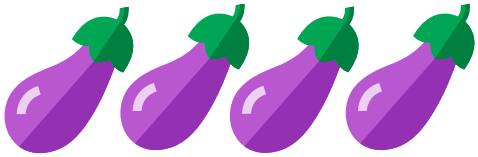

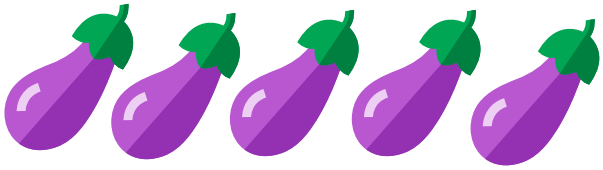

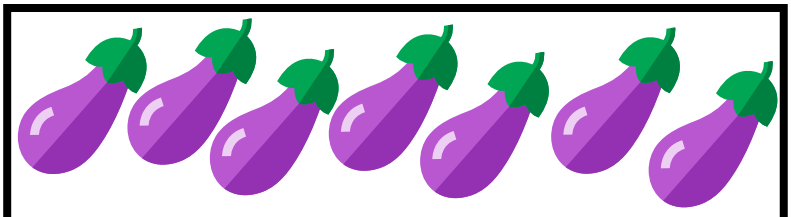

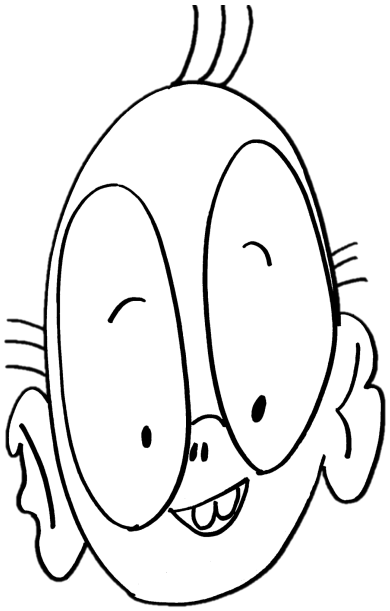

Count the number of eggplants and write that number.
Mo needs ONE MORE potatoes and ONE LESS carrots.
Draw out your work.

Zombie Math

Answer the problems using the space provided to draw out your work.

If Mo picked 31 tomatoes, and 6 were rotten, how many of his tomatoes were still good to cook with?

If Mo planted 24 pumpkin seeds, and a squirrel dug up 9 seeds, how many of his pumpkin seeds were left to grow?

If Mo had a basket of 35 onions and 11 accidentally fell out, how many onions were still left in his basket?

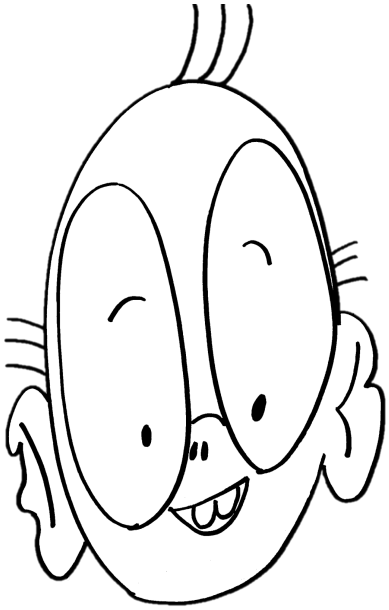

Mo picked 40 peppers. Twenty-five were sweet and the rest were spicy. How many spicy peppers did he end up picking?

Zombie Math

Answer the problems using the space provided to draw out your work.

If Mo had 8 tomatoes, and he cut each tomato in half for his Gazpacho, how many pieces of tomatoes did he put in his soup?

If Mo had 4 cucumbers, and he sliced each cucumber into 5 pieces for his salad, how many slices of cucumber did he garnish on his salad?

If Mo chops 6 onions into 4 pieces for his veggie pizza, how many pieces of diced onions are on his pizza?

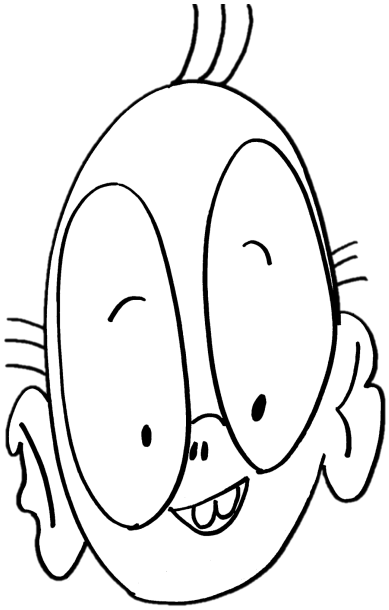

If Mo cuts 9 zucchini into 3 equal pieces to fry, how many zucchini fries will he make?

Zombie Math